الإدارة المركزية لتطوير المناهج
إدارة تنمية مادة العلوم

برعاية معالى وزير التربية والتعليم
السيد الاستاذ / محمد عبد اللطيف

وتوجيهات مساعد الوزير لشئون تطوير المناهج التعليمية والمشرف على الادارة المركزية لتطوير المناهج

د/ اكرم حسن

أداءات وتقييمات

Science- grade 6

علوم الصف السادس الابتدائى

لجنة الاعداد والمراجعة

خبراء مكتب تنمية مادة العلوم

اشراف علمى

مستشار العلوم

د/ عزيزه رجب خليفة

الإدارة المركزية لتطوير المناهج
إدارة تنمية مادة العلوم
2024 - 2025

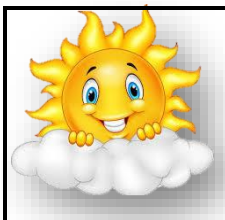

HOMEWORK
2nd WEEK

Subject: Science

Grade: 6

Unit: 3(Water, Weather and climate)

First Concept: energy transfer through water cycle

1- Choose the right answer :

a) The three main steps make up water cycle are …….

1. Evaporation – condensation – runoff
2. Melting – condensation – evaporation
3. Melting — runoff - condensation
4. Precipitation – runoff - evaporation

b) Evaporation refers to the transformation from ……. state to …… state

1. a liquid _ a solid
2. a solid _ a liquid
3. a liquid _ a gas
4. a solid _ a gas

c) Transpiration represents ……. of water vapor in the air.

1. 5%
2. 10%
3. 20%
4. 40%

الإدارة المركزية لتطوير المناهج
إدارة تنمية مادة العلوم
2024 - 2025

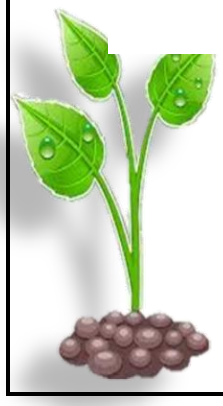

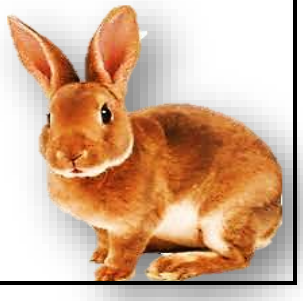

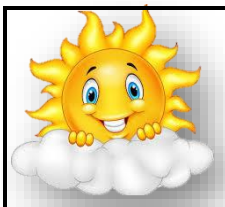

الإدارة المركزية لتطوير المناهج
إدارة تنمية مادة العلوم

d) The …… forms when many tiny water droplets together.
   1. Rain
   2. Cloud
   3. Water vapor
   4. Fog

2- Put (√) or (X) :

a) Evaporation occurs as a result of gaining heat energy ( )
b) Small lakes dry as a result of the runoff ( )
c) Condensation occurs when a gas is heated and turning to a liquid ( )
d) Convection currents in atmosphere help in determining regional climates. ( )

3-

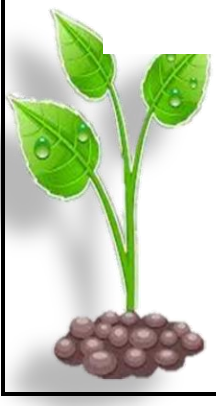

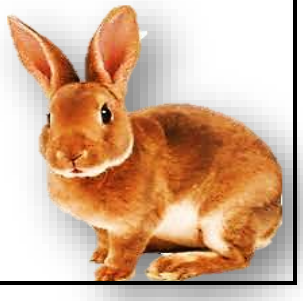

Third question :

What is the relation between the convection and the condensation?

الإدارة المركزية لتطوير المناهج
إدارة تنمية مادة العلوم
2024 - 2025